# Position vs Time Graph

Your turn . . .

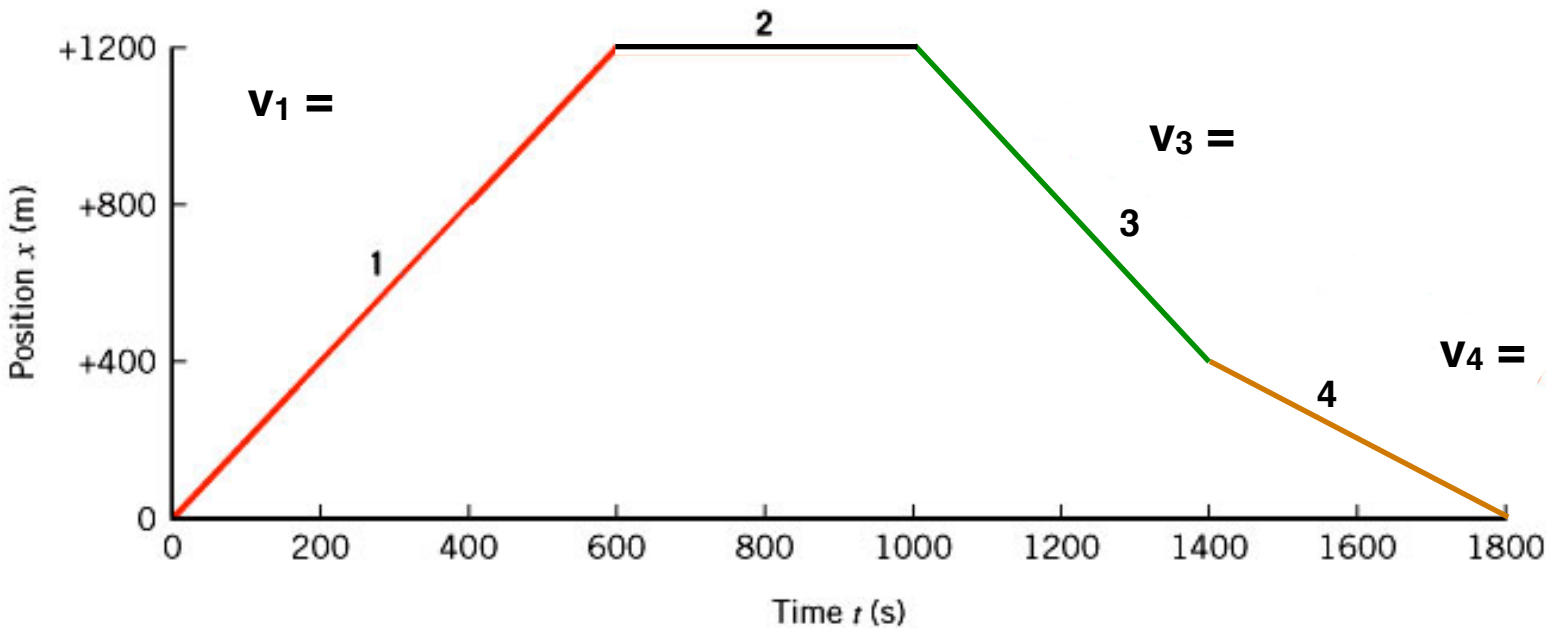

using a ruler show the rise over the run find the velocity in each segment

$v_2$ =

$v_1$ =

$v_3$ =

$v_4$ =

Write a scenario for the following graph. Think about it. Be original.

| 1 | 2 | 3 | 4 |
|---|---|---|---|
| | | | |

# POSITION VS TIME GRAPHS

***What is the average velocity in each scenario?***

## Position - Time Graphs

A) Tony walks to the store.*

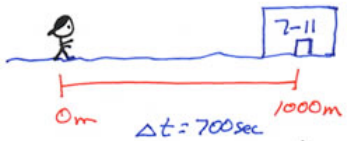


* he walks slowly and at the same pace.

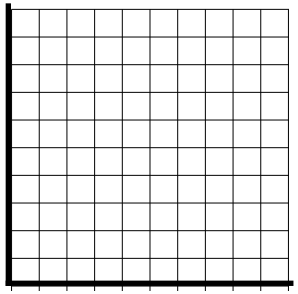

B) Tony runs to the store.*

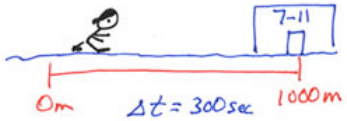


* he runs at the same speed.

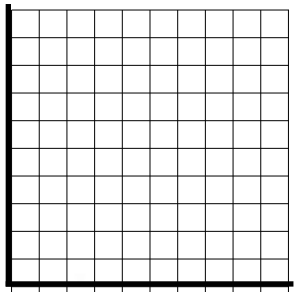

C) Tony walks to the store, gets tired and rests, then runs to the store.*

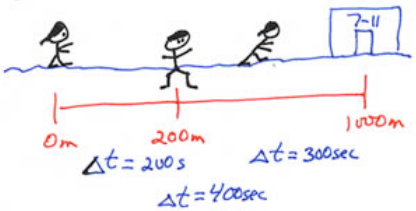


* store is closing, it's 1:45am!

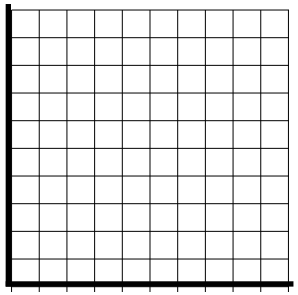

## Position - Time Graphs

A) After getting to the store Tony walks back home.*

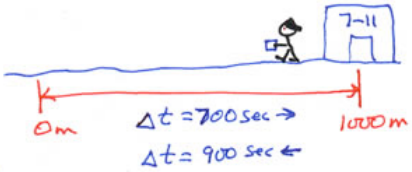


* he lolligags back home.

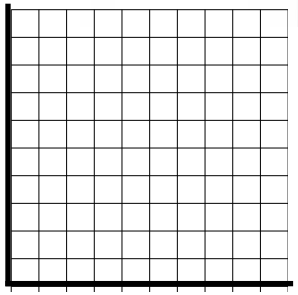

B) Tony forgot to buy munchies so he runs back to the store with a changing speed

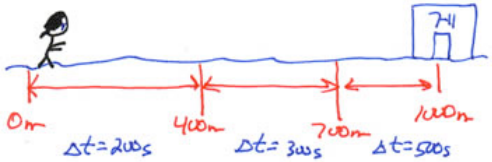


He borrows some kids skate board and returns home.

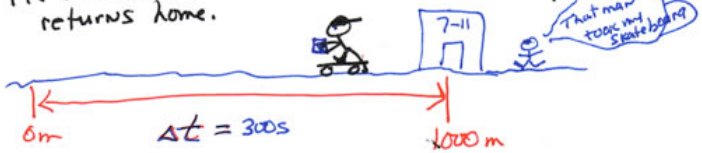


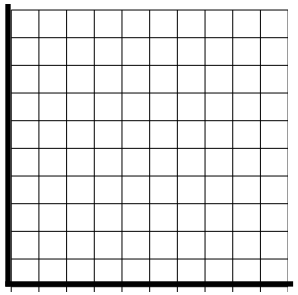